FirstRanker.com
Firstranker's choice
www.FirstRanker.com www.FirstRanker.com

Roll No. | | | | | | | | | | | | Total No. of Pages : 04

Total No. of Questions : 03

B. Architecture (Sem.–2)

ARCHITECTURAL DRAWING-II

Subject Code : AR-126

M.Code : 45012

Time : 04 Hrs. Max. Marks : 70

INSTRUCTIONS TO CANDIDATES :

1. All the questions are compulsory.
2. The location of picture plane, station point, and horizon level is to be decided by the students themselves.
3. Assume any missing data and mention the same
4. Credit will be given for neat drafting.
5. The figures attached are not to scale.
6. All the dimensions given are in millimeters.

UNIT-I

1. Draw a ONE point perspective view by plan method of the object whose plan and elevation are given in Figure-1. (25)

2. Draw a TWO point perspective view by plan method of the object whose plan and elevation are given in Figure-2. (25)

UNIT-II

3. Draw sciography in plan of the objects given in Figures 3, and 4. (10×2=20)

www.FirstRanker.com

www.FirstRanker.com

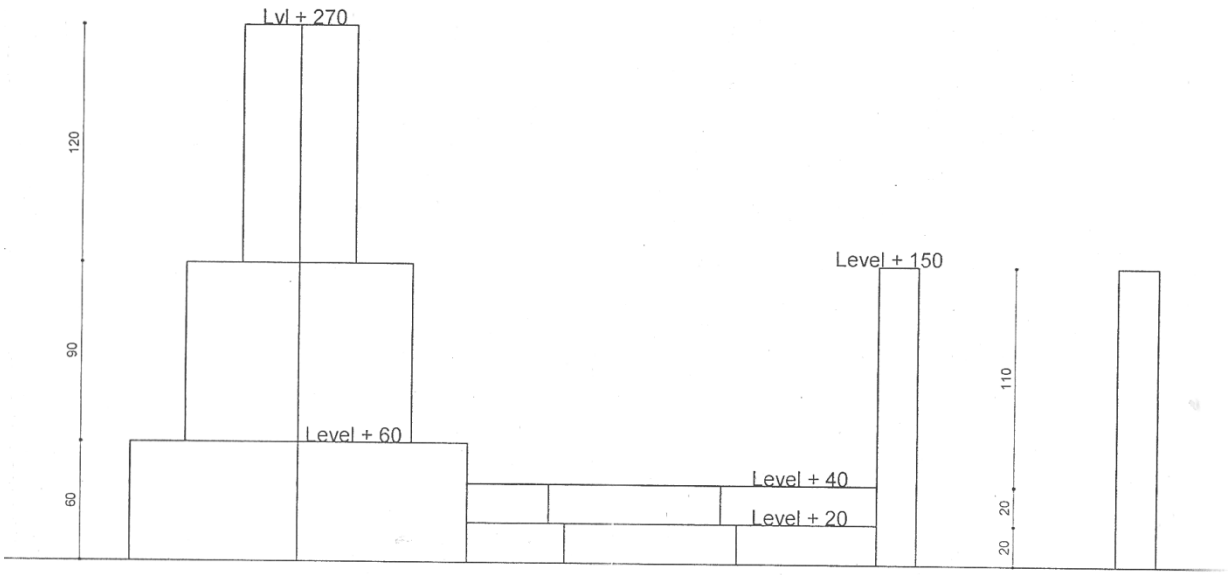

ELEVATION

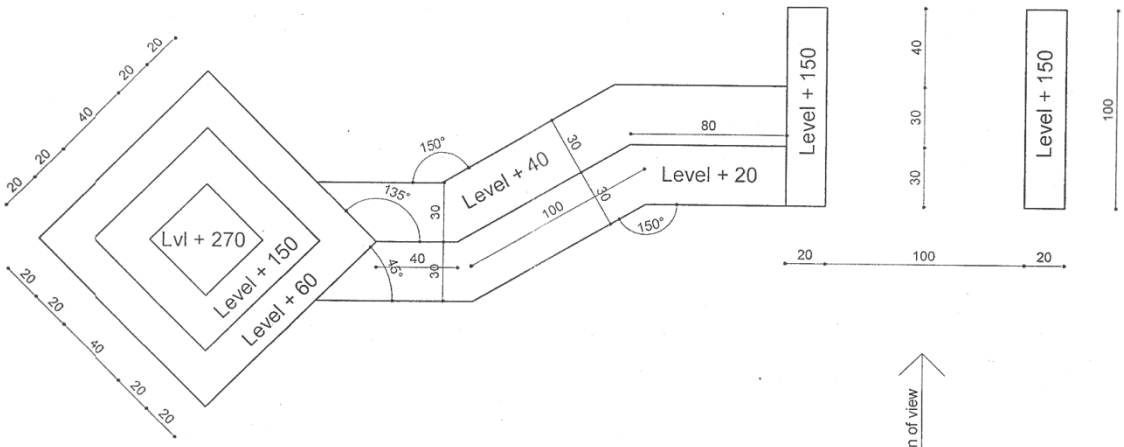

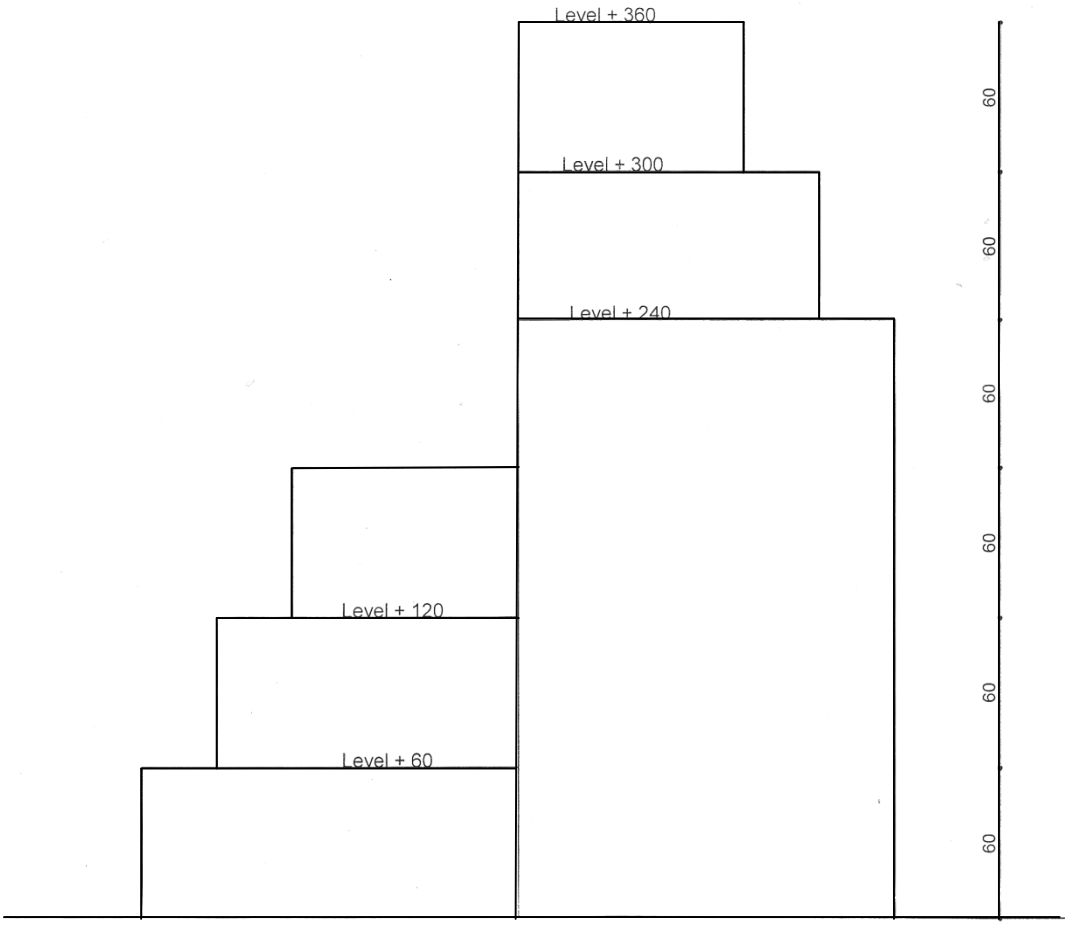

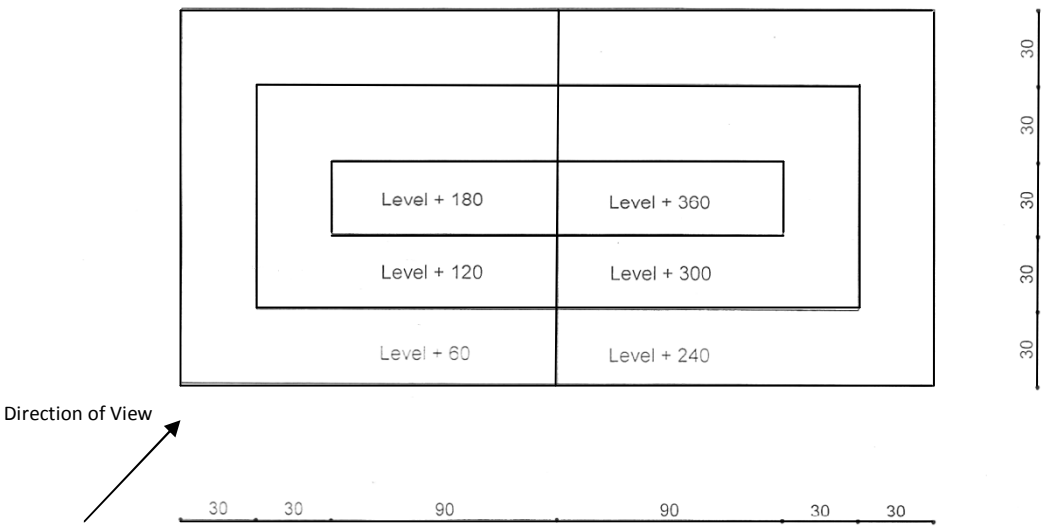

PLAN

FIG - 1

FirstRanker.com
Firstranker's choice
www.FirstRanker.com www.FirstRanker.com

FIG - 2

www.FirstRanker.com

FirstRanker.com
Firstranker's choice
www.FirstRanker.com www.FirstRanker.com

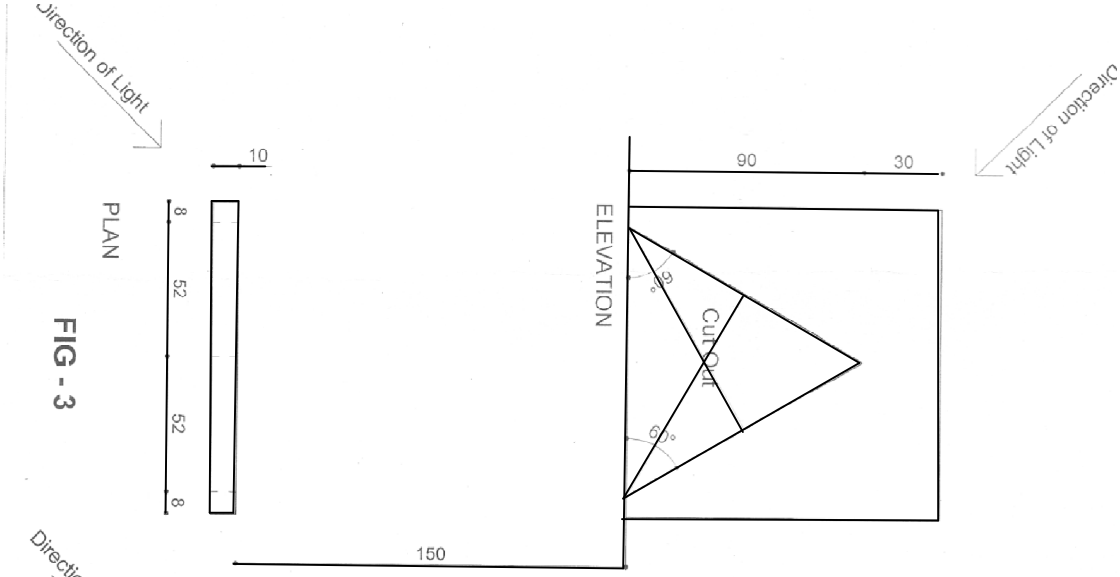

FIG - 3

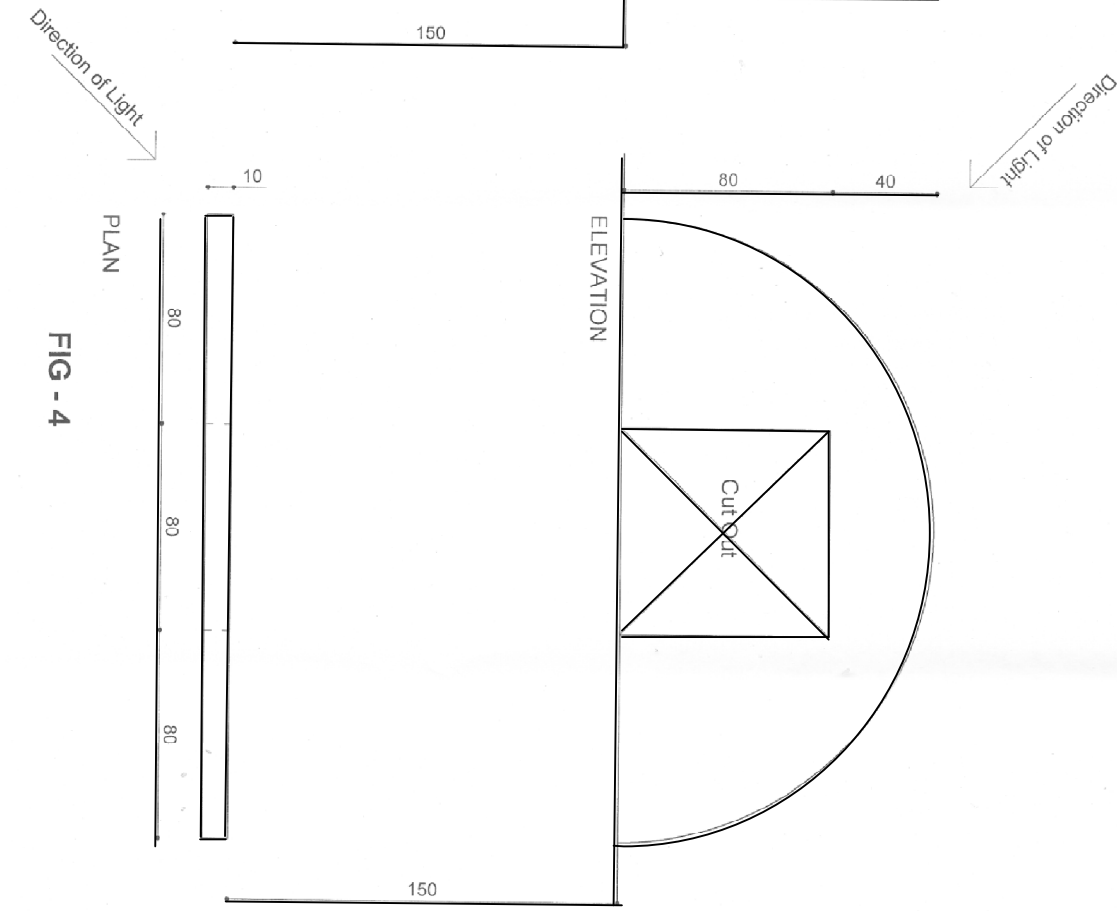

FIG - 4

NOTE : Disclosure of Identity by writing Mobile No. or Making of passing request on any page of Answer Sheet will lead to UMC against the Student.

www.FirstRanker.com