FirstRanker.com
Firstranker's choice
www.FirstRanker.com www.FirstRanker.com

Roll No. | | | | | | | | | | | | | Total No. of Pages : 04

Total No. of Questions : 04

B. Arch. (2012 & Onwards) (Sem.–3)

ARCHITECTURAL DRAWING–III

Subject Code : BACH-303

M.Code : 70415

Time : 04 Hrs. Max. Marks : 50

INSTRUCTIONS TO CANDIDATES :

1. Attempt TWO question selecting ONE question from EACH UNIT.
2. All questions carry equal marks.
3. Due weightage shall be given to neatness and drafting.

UNIT-I

1.

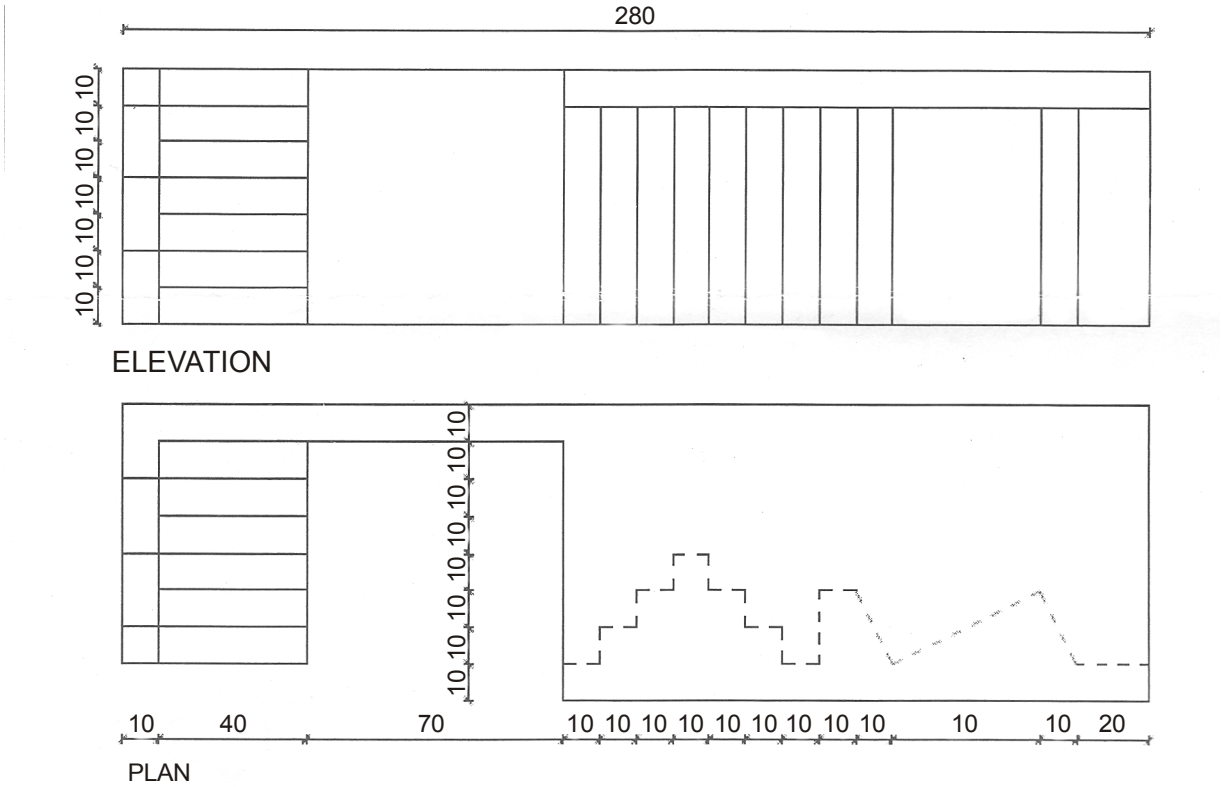

Draw the plan and elevation as shown in figure 1 and cast the sciography.

2.

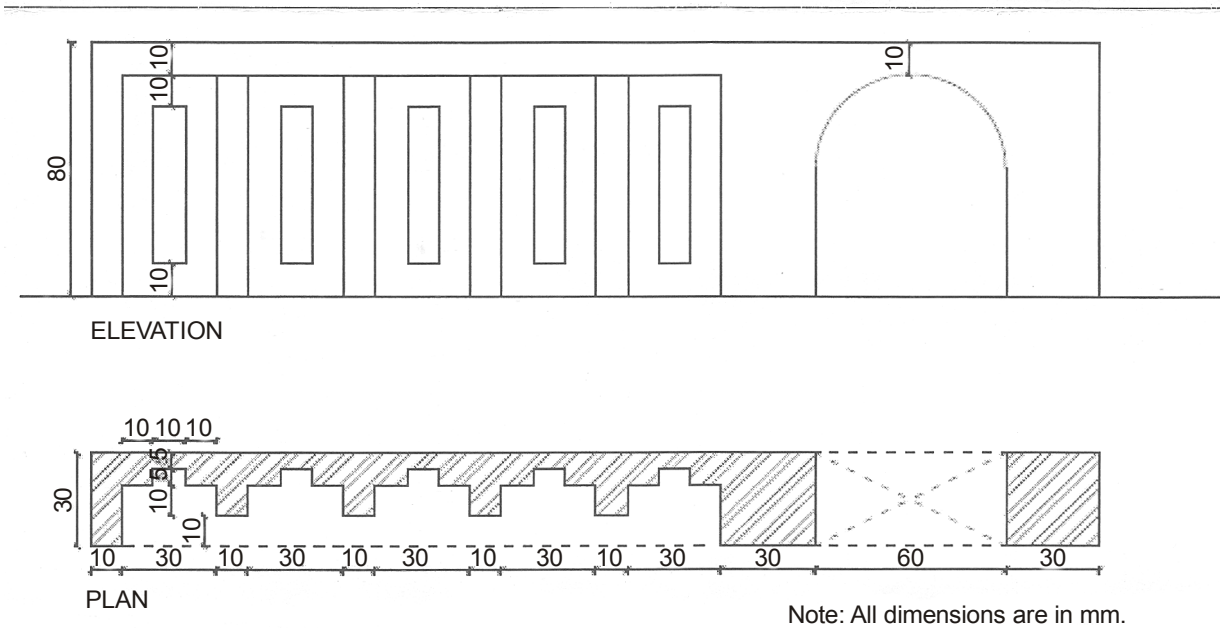

FIGURE 1

Draw the plan and elevation as shown in figure 2, develop the axonometric view and cast the sciography in plan, elevation as also in the axonometric view.

UNIT-II

3. Draw the two-point perspective of the object whose plan and elevation are shown in figure 3. Consider eye level at 250 mm above ground level.

4. Draw the one-point perspective of the object whose plan and elevation are shown in figure 4.

www.FirstRanker.com

www.FirstRanker.com

Note : All dimensions are in mm.
Note to scale. Choose appropriate scale.

Note: All dimensions are in mm.
Not to scale. Choose appropriate scale.

FIGURE 2

FirstRanker.com
Firstranker's choice
www.FirstRanker.com www.FirstRanker.com

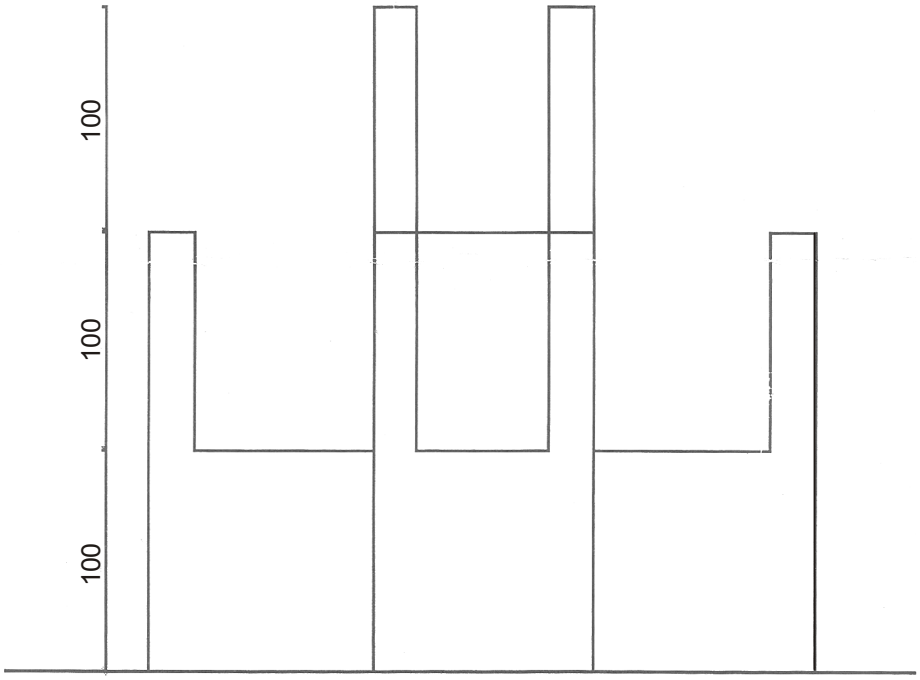

ELEVATION

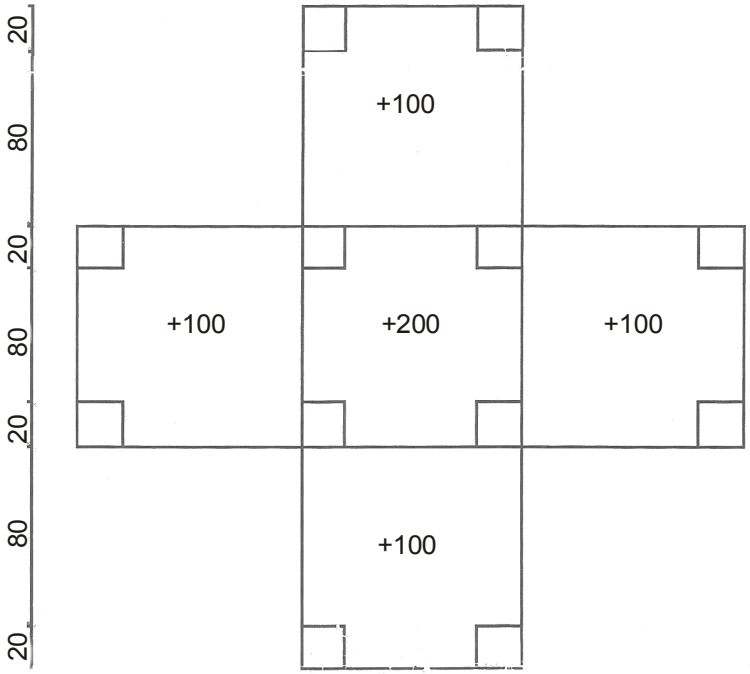

PLAN

Note: All dimensions are in mm.
Not to scale. Choose appropriate scale.

FIGURE 3

www.FirstRanker.com

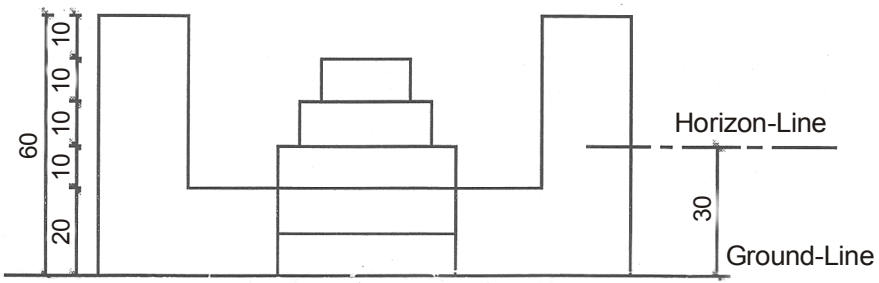

ELEVATION

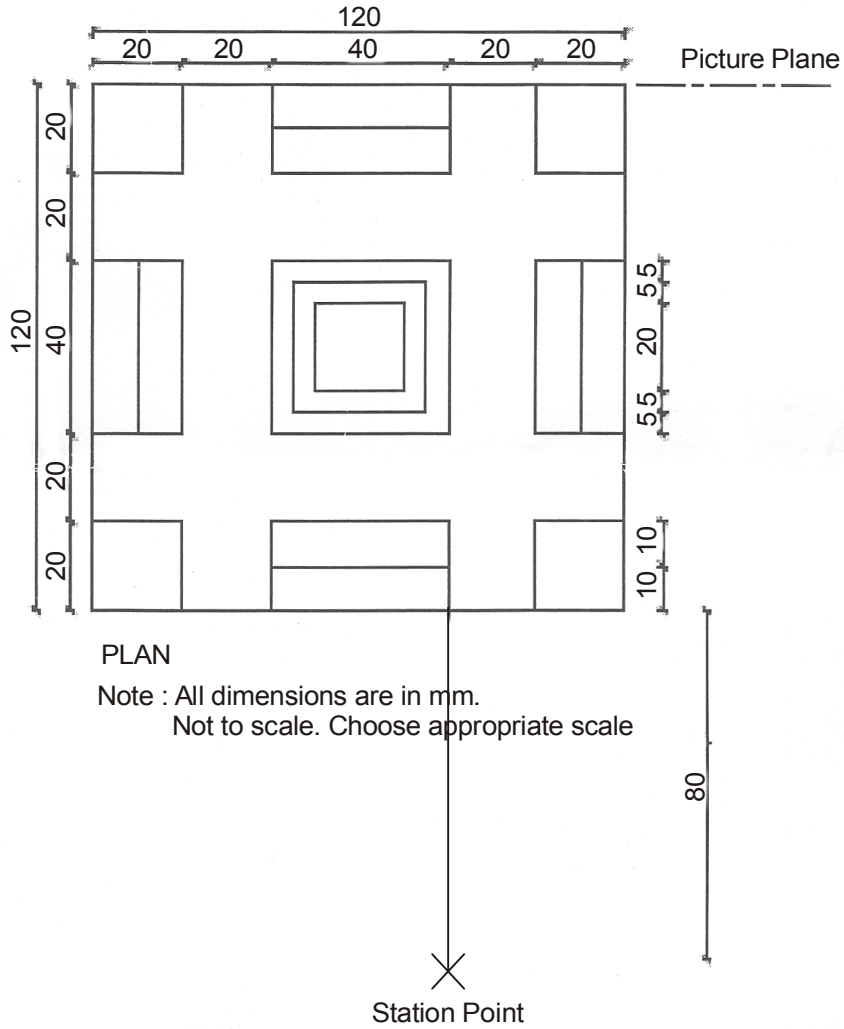

PLAN

Note : All dimensions are in mm.
Not to scale. Choose appropriate scale

Figure 4

NOTE : Disclosure of Identity by writing Mobile No. or Making of passing request on any page of Answer Sheet will lead to UMC against the Student.