FirstRanker.com
Firstranker's choice

Printed Pages : 2 Roll No. | | | | | | | | | | | | FE201

www.FirstRanker.com www.FirstRanker.com

**B.TECH.**

**THEORY EXAMINATION (SEM–II) 2016-17**

**BASIC ELECTRICAL ENGINEERING**

***Time : 3 Hours*** ***Max. Marks : 100***

***Note :*** *Be precise in your answer. In case of numerical problem assume data wherever not provided.*

## SECTION – A

**1. Explain the following:** **10 x 2 = 20**

**(a)** Define unilateral and bi-lateral elements.

**(b)** What are the advantages of three phase system over the single phase system?

**(c)** Why the series resonance is called the voltage resonance?

**(d)** What do you understand by an accepter and rejector circuit?

**(e)** Why damping torque in necessary for an analog type instruments?

**(f)** What do you know about phase sequence in a three phase supply system?

**(g)** How hysteresis loss can be minimised in a transformer?

**(h)** Write the function of commutator in a DC generator.

**(i)** Name any two motors, which can be used for purpose of constant speed.

**(j)** Why condensor is necessary to be connected in ceiling fan?

## SECTION – B

**2. Attempt any five parts of the following questions:** **5 x 10 = 50**

**(a)**

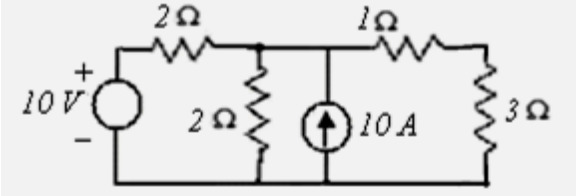

Find the current in 3 ohm resistance by loop current method and verify the answer by node voltage method.

**(b)**

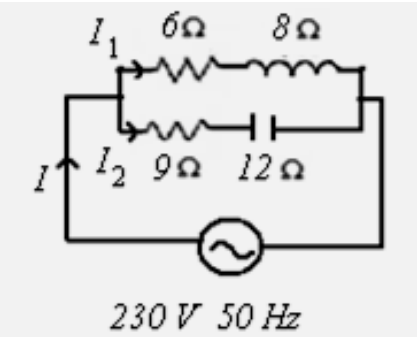

For the parallel circuit shown in figure, calculate the following;

**(i)** Current through each branch

**(ii)** Total current drawn and power factor of complete circuit.

**(iii)** Equivalent impedance of the circuit.

**(iv)** Draw phasor diagram

**(c)** Define power factor? What are causes and effects of low power factor? What are the methods to improve the power factor of an ac circuit?

**(d)** A Series R-L-C circuit consists of a resistance of 10Ω an inductance of 0.1H and a capacitance of 8μf. Determine;

(i) the resonance frequency, (ii) the Q factor of the circuit at resonance,

(iii) Band width (iv) the half power frequencies

www.FirstRanker.com

FirstRanker.com
Firstranker's choice

(e) What are the power losses in a transformer? Define efficiency and obtain the condition for a transformer, when it operates at its maximum efficiency.

www.FirstRanker.com www.FirstRanker.com

**(f)** Explain construction and working of attraction type moving iron instrument. List the advantages and disadvantages of these instruments.

**(g)** A 20 KW, 250V dc shunt machine has armature and field resistances 0.1 ohm and 125 ohm respectively. Calculate the emf developed in armature when running (i) as a generator delivering 20 KW output (ii) as a motor taking 20 KW input.

**(h)** Write the working principle of a three phase induction motor. Draw its torque-slip characteristics and show operating, breaking and generating regions of motor.

## SECTION – C

**Attempt any two of the following questions:** **2 x 15 = 30**

**3.** **(a)** State and prove maximum power transfer theorem.

**(b)**

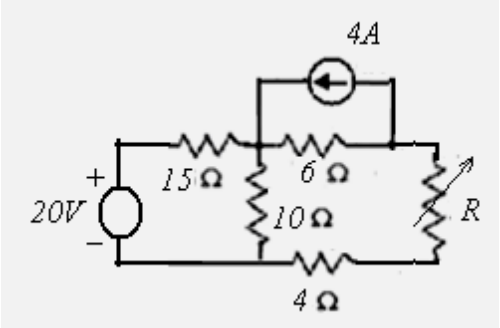

Find the value of resistance R for maximum power transfer in the circuit shown. Also obtain the value of maximum power.

**4.** **(a)** Discuss the Quality factor and Bandwidth in detail.

The power of a 400 volts, 3-phase, star connected 3-phase circuit is measured by two-wattmeter method. If the readings of both wattmeter's are found to be 50 kW and 30 kW, then calculate the followings;

(i) Circuit power factor

(ii) Total active and reactive power.

(iii) Line current drawn by the circuit.

(iv) Impedance per phase

www.FirstRanker.com

**5.** **(a)** A moving coil instrument gives a full scale deflection of 20 mA when a potential difference of 50 mV is applied. Calculate the series resistance to measure 500 V on full scale.

**(b)** Explain double field revolving theory.

**(c)** Write applications of three phase synchronous motor.