www.firstranker.com

Code No: 07A51004 **R07** **Set No. 2**

III B.Tech I Semester Examinations,November 2010
PROCESS CONTROL INSTURMENTATION
Common to Instrumentation And Control Engineering, Electronics And Instrumentation Engineering

Time: 3 hours **Max Marks: 80**

Answer any FIVE Questions
All Questions carry equal marks

⋆⋆⋆⋆⋆

1. Write short notes on:
   (a) Cavitation.
   (b) Flashing. [8+8]
2. (a) Discuss relative advantages and disadvantages of proportional, integral and derivative actions.
   (b) Discuss the effect of proportional control action on the closed loop response of process. [8+8]
3. (a) Realize a hydraulic derivative controller with a neat sketch and explain the operation.
   (b) Draw the P+I+D electronic controller and derive the expressions for output voltage. [8+8]
4. (a) Explain, how a 4-20mA current signal converts into 3-15PSI pressure signal in process industries with neat diagram.
   (b) Mention the role of the above device in process industries. [10+6]
5. (a) What control strategy is needed for improved performance when input and output of a process is affected by significant disturbance?
   (b) What is compensation in a closed operation? Explain with neat diagram. [8+8]
6. (a) What are multi capacity systems? Give one example and explain why it is called so.
   (b) Write the differential equation for this system and determine the transfer function. [8+8]
7. (a) What is Optimum-tuning control? What are its different approaches?
   (b) How are the interactions in control being channelized to optimize the control action in a boiler? [8+8]
8. A unity feedback system has an open loop transfer function for the unit step input. Compute the ISE, ITSE. Calculate the optimal values for a>0 which minimizes ISE, ITSE.
   $G(s) = \frac{K}{S(S+2a)}$ [16]

⋆⋆⋆⋆⋆

www.firstranker.com

www.firstranker.com

Code No: 07A51004 **R07** **Set No. 4**

III B.Tech I Semester Examinations,November 2010
PROCESS CONTROL INSTURMENTATION
Common to Instrumentation And Control Engineering, Electronics And Instrumentation Engineering

Time: 3 hours **Max Marks: 80**

Answer any FIVE Questions
All Questions carry equal marks

⋆⋆⋆⋆⋆

1. (a) Draw a neat sketch of hydraulic amplifier and explain the operation.
   (b) A proportional pneumatic controller has equal area bellows. If 3 - 5 psi signals are used on input and output, find the ratio of P_1V/S distance that provide 25% proportional band. [8+8]
2. (a) What is control valve? List types of control valves. Discuss about any one type of valve in detail with a neat sketch.
   (b) Elaborate on control valve sizing. What are various steps needed to select control valve size, Explain. [8+8]
3. Discuss the tuning of controllers using:
   (a) Cohen-coon method
   (b) Zeigler-Nichols method. [8+8]
4. (a) Write short notes on valve positioners.
   (b) A springless actuator has a diaphragm of 100 sq.in. area, its position operates from 3 to 15 PSI. The cushion pressure is set to 5 PSI. What is the range of thrust loadthatcanbeaccommodated? [8+8]
5. (a) What are the different types of process variables?
   (b) Name all the variables of a liquid heating tank heated by electric current in a heater. [6+10]
6. (a) Discuss the effect of an integral control action on the closed loop response of first order process.
   (b) With a neat sketches, explain the principle of derivative control action. Summarize its characteristics. [8+8]
7. (a) When do you propose single loop control schemes? List the different tuning schemes of PID controllers.
   (b) Explain how decay ratio is used for evaluation of the performance of a process? [8+8]
8. (a) What is the effect of external feedback in cascade control system? Illustrate it with suitable example.

FIRSTRANKER

www.firstranker.com

www.firstranker.com

(b) Explain clearly about the tuning of cascade controllers with appropriate examples. [8+8]

⋆⋆⋆⋆⋆

FIRSTRANKER

www.firstranker.com

www.firstranker.com

Code No: 07A51004 **R07** **Set No. 1**

III B.Tech I Semester Examinations,November 2010
PROCESS CONTROL INSTURMENTATION
Common to Instrumentation And Control Engineering, Electronics And Instrumentation Engineering

Time: 3 hours **Max Marks: 80**

Answer any FIVE Questions
All Questions carry equal marks

⋆ ⋆ ⋆ ⋆ ⋆

1. (a) With a neat diagram, explain the realization of an electronic two position controller with adjustable neutral zone.
   (b) List the advantages and disadvantages of pneumatic control systems. [10+6]
2. (a) Explain few control schemes in boiler system.
   (b) Explain the control schemes used in distillation column. [8+8]
3. Explain the following with neat diagrams:
   (a) Pneumatic booster.
   (b) Valve positioner. [8+8]
4. (a) Discuss the dynamics of thermal temperature process with an example.
   (b) Explain the single & multi capacity processes with an example. [8+8]
5. (a) Explain how controller settings for minimum error integral are obtained?
   (b) Determine the effective system parameters from the following transient response, and predict the critical frequency and maximum gain $K_C = 0.6\ K_C$ max, $T_R = P_4/2.0$; $T_0 = P_V/\ 8$ [8+8]
6. (a) Discuss the relative advantages and disadvantages of various controller modes.
   (b)

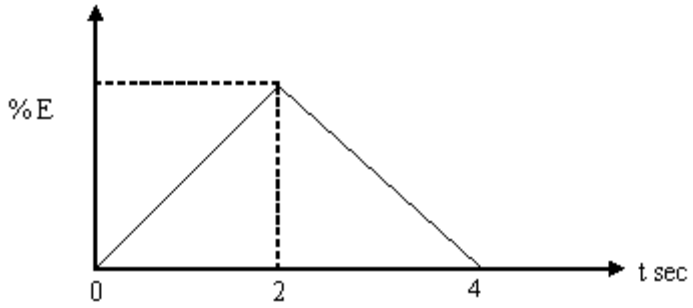

Figure 1:

A three mode controller has $K_P = 2.5$; $K_i = 2.5\ S^{-1}$; $K_d = 2$sec and $P_I = 30\%$. Plot the controller output as function of time for the following error. as shown in figure 1 [8+8]

www.firstranker.com

www.firstranker.com

7. Find the proper valve coefficient, for pumping a liquid flow rate of 600gal/min with a maximum pressure difference of 55 PSI. The liquid specific gravity is 1.3. [16]

8. (a) What is the value of the proportional gain Kc for a pure dead-time system according to the Cohen-Coon settings? Is it reasonable? Explain.

   (b) Discuss the merits and demerits of optimum settings by trial and error method for PID controller. [8+8]

⋆⋆⋆⋆⋆

FIRSTRANKER

www.firstranker.com

www.firstranker.com

Code No: 07A51004 **R07** **Set No. 3**

III B.Tech I Semester Examinations,November 2010
PROCESS CONTROL INSTURMENTATION
Common to Instrumentation And Control Engineering, Electronics And Instrumentation Engineering

Time: 3 hours **Max Marks: 80**

Answer any FIVE Questions
All Questions carry equal marks

⋆⋆⋆⋆⋆

1. (a) Explain with a neat sketch, the realization of a hydraulic proportional controller.
   (b) Derive the expression for output voltage of an electronic derivative controller with a neat sketch. [8+8]

2. In the Zeigler-Nichols method, the critical gain was found to be 4.2, and the critical period was 2.21 min. Find the standard settings for,
   (a) Proportional-mode control,
   (b) PI control, and
   (c) PID control. [4+6+6]

3.

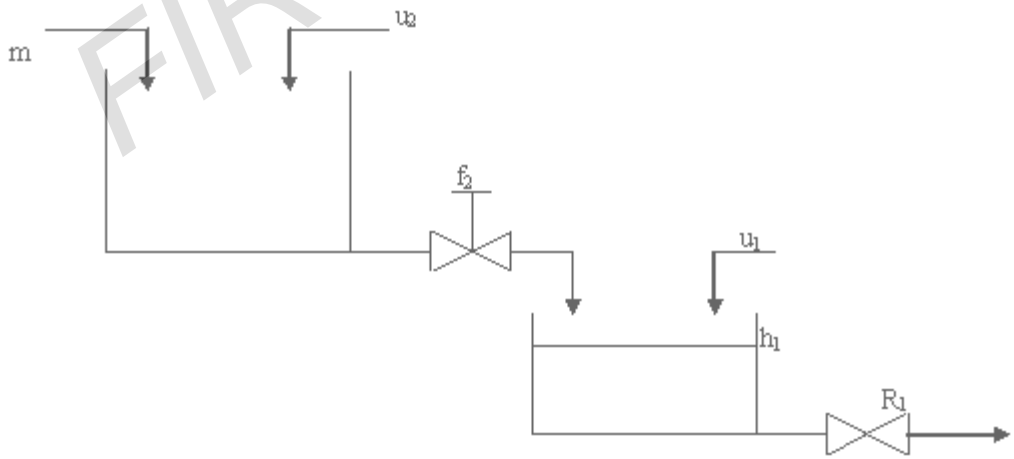

Figure 2:

(a) Write the differential equations for the following level process and hence derive the transfer function of the system. as shown in figure 2

   (b) Say whether the above systems is interacting or non interacting systems, give time constants. [12+4]

4. (a) Explain the method of boiler level control using cascade operation.
   (b) Explain the control of boiler level using feed forward operation. [8+8]

www.firstranker.com

www.firstranker.com

5. (a) Write short notes on Hydraulic actuators.
   (b) A hydraulic system uses a working piston of radius 6cm and forcing piston of radius 1cm.
      i. Find the working force resulting from 200N applied force
      ii. Find the hydraulic pressure. [8+8]

6. (a) What is anticipatory control action? Describe with an equation. Summerize the characteristics.
   (b)

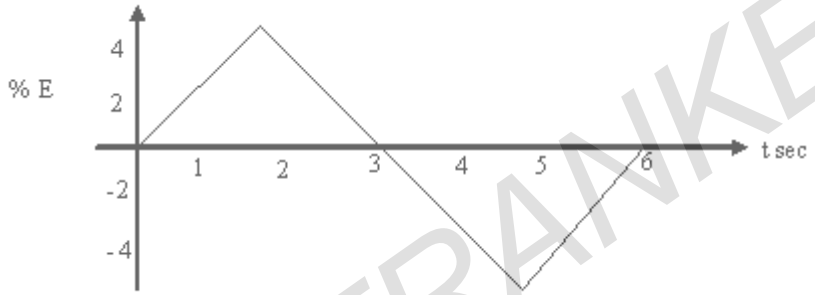

Figure 3:

A PD controller has $K_P = 2.0$; $K_D = 2$sec; $P_O = 40\%$. Plot the controller output for the following as shown in figure 3 input. [8+8]

7. (a) List the different simple performance criteria and explain each.
   (b) A unit feedback system has the forward path transfer function $G(s) = \frac{K}{S(S+a)}$. Determine the value of 'a' which minimizes the ISE by taking K as constant. [8+8]

8. A valve discharges from a tank with a head of 20ft. of water to a tank with a head of 10ft. and maximum flow rate is 100gpm. what should be the size of the valve? [16]

⋆⋆⋆⋆⋆

www.firstranker.com