FirstRanker.com
Firstranker's choice
www.FirstRanker.com www.FirstRanker.com

Roll No. | | | | | | | | | | | | Total No. of Pages : 02

Total No. of Questions : 09

B.Tech.(EE) PT (Sem.–1)

CIRCUIT THEORY

Subject Code : BTEE-301

Paper ID : [A2224]

Time : 3 Hrs. Max. Marks : 60

INSTRUCTIONS TO CANDIDATES :

1. SECTION-A is COMPULSORY consisting of TEN questions carrying TWO marks each.
2. SECTION - B & C. have FOUR questions each.
3. Attempt any FIVE questions from SECTION B & C carrying EIGHT marks each.
4. Select atleast TWO questions from SECTION - B & C.

SECTION-A

1. Answer briefly :

a. Differentiate between loop analysis and nodal analysis.

b. State reciprocity theorem.

c. What do you mean by independent and dependent sources? Explain.

d. Find the Laplace transform of a unit step function.

e. List the advantages of m derived filters.

f. List the various conditions for transfer function.

g. What do you mean by network functions? Explain.

h. Discuss the classification of the filters.

i. What do you mean by propagation constant? Explain.

j. Differentiate between analysis and synthesis.

www.FirstRanker.com

www.FirstRanker.com

SECTION-B

2. State and prove Thevenin's theorem by citing a suitable example.

3.

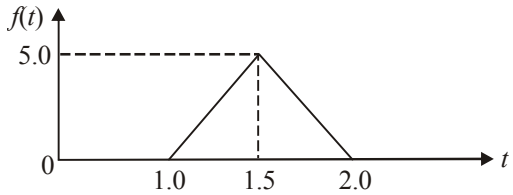

Figure - 1

Obtain the Laplace transform of the signal shown below in Figure.

4. Discuss the concept of poles and zeros in a network function. Also discuss the restrictions on the location of poles and zeros in the driving point functions.

5. In a RC series circuit R = 1 ohm and C = 0.5 farad. Find the current i(t) if an exponential voltage $v(t) = 10e^{-t}$ is suddenly applied at t = 0. Assume no initial charge in the capacitor.

SECTION-C

6. Design a constant-k band pass filter with cut off frequencies of 2 kHz and 5 kHz and nominal characteristic impedance of 600 ohm.

7. Find the first and second forms of Cauer network for the function

$$Z(s) = \frac{s^2 + 5s + 4}{s^2 + 2s}$$

8.

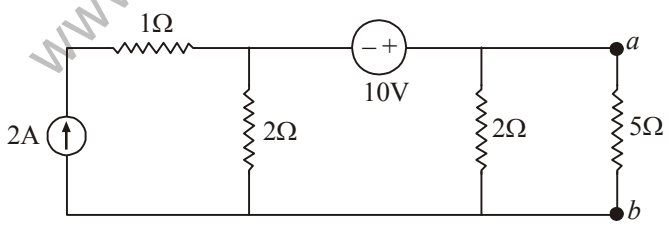

Figure - 2

Use Norton's theorem to find out the current in 5 ohm resistor across a-b terminals of the network as shown in Figure 2.

9. Explain the following :

   a. Design of m-derived filters.

   b. Composite Filters.

www.FirstRanker.com