www.FirstRanker.com || www.FirstRanker.com || www.FirstRanker.com || www.FirstRanker.com

Code: R7100406

R7

B.Tech I Year (R07) Supplementary Examinations, June 2013

NETWORK ANALYSIS

(Common to ECE, EIE, E.Con.E and ECC)

Time: 3 hours Max Marks: 80

Answer any FIVE questions

All questions carry equal marks

*****

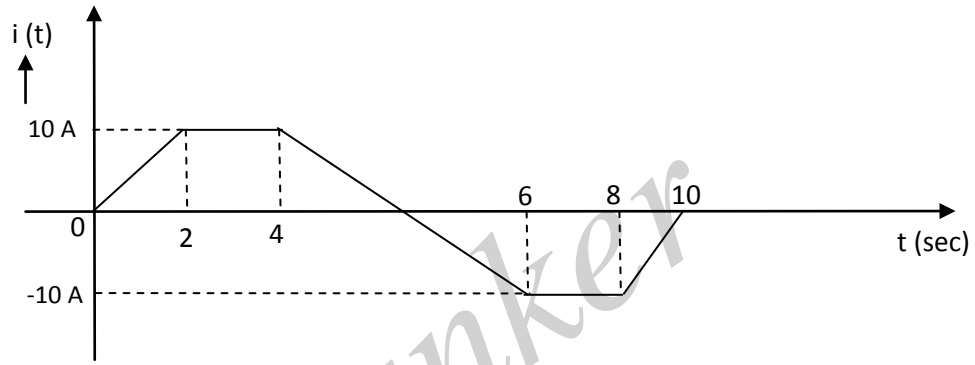

1 (a) Explain active elements in detail.

(b) A pure inductance of 3 mH carries a current of the wave form shown in figure. Sketch the waveform of V (t) and P (t). Determine the average value of power.

2 (a) Define and explain self – inductance and mutual – inductance.

(b) Two coupled coils of L_1 = 0.8 H and L_2 = 0.2 H have a coupling coefficient k = 0.9. Find the mutual inductance M. Derive the expression used.

3 (a) Show that the resonant frequency ω_0 of an RLC series circuit is the geometric mean of ω_1 and ω_2, the lower and upper half power frequencies respectively.

(b) Given a series RLC circuit with R = 10 ohms, L = 1 mH and C = 1 μF is connected across a sinusoidal source of 20 V with variable frequency. Find:
(i) The resonant frequency. (ii) Q factor of the circuit at resonant frequency. (iii) Half power frequencies.

4

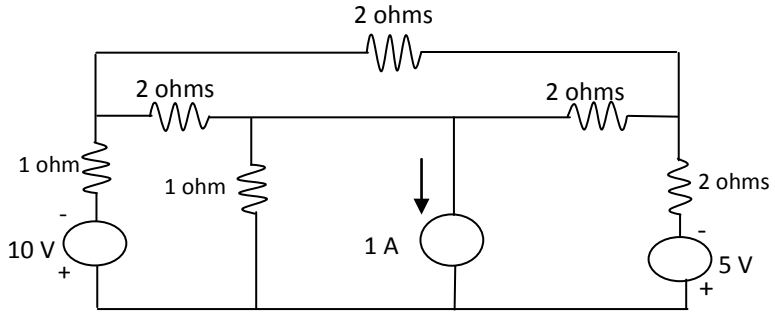

For the above network, draw (i) Graph. (ii) Tree. (iii) Dual network and also write down the procedure to draw dual network.

Contd. in Page 2

www.FirstRanker.com || www.FirstRanker.com

www.FirstRanker.com || www.FirstRanker.com || www.FirstRanker.com || www.FirstRanker.com

Code: R7100406

R7

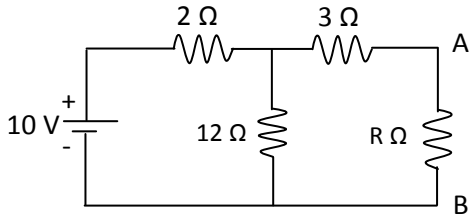

5 (a) State and explain Tellegens theorem.
(b) When the load impedance R draws the maximum power? Find the maximum power delivered to the load by using maximum power transfer theorem for the given network.

6 (a) Derive the relation between Z and ABCD parameters in a two port network.
(b) Define and explain h-parameters of a two port network.

7 A 50 Hz, 400 V (peak value) sinusoidal voltage is applied at t = 0 to a series RL circuit having resistance 5 ohms and inductance 0.2 H. Obtain an expression for current at any Instant 't', Calculate the value of transient current 0.01 sec after switching ON.

8 (a) Write short notes on m-derived low pass filter.
(b) Design m-derived low pass filter having a cut of frequency of 1 KHz, resonant frequency of 1200 Hz and design impedance of 500 ohms.

*****

FirstRanker

www.FirstRanker.com || www.FirstRanker.com